PiAcademy

7+ Mathematics
Test Paper - 2

Instructions:

1. Do not open this booklet until you are told to do so.
2. You will have 45 minutes to do the test.
3. You may work the questions out in your head, or by writing on the white area around the question.
4. Write the answer on the question paper itself in the space provided for the answer. Each blank carries 1 mark.
5. If you have written the wrong answer, erase it or cross it out and write the new one. Make sure that your final answer is clear. You will not lose marks for crossing out.
6. No Marks are lost for an incorrect answer.

Symbols used:

Go to the next page.

Do not turn the page until told to do so.

Stop working and await instructions.

1. What is $\frac{1}{4}$ of 16?

_____

2. On the line underneath each shape write a fraction to show how much each is shaded.

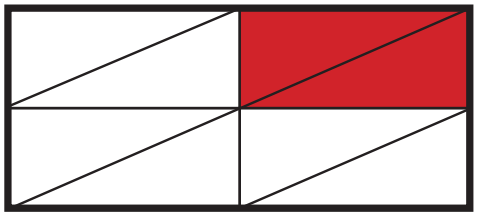

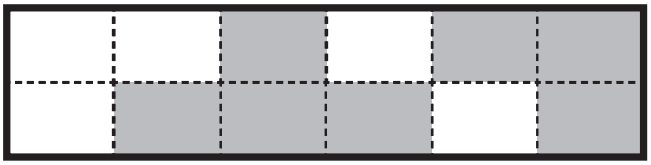

_____ _____

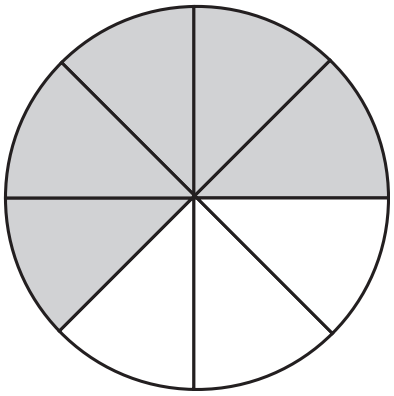

_____

© piacademy.co.uk - All rights reserved
Visit piacademy.co.uk/7-plus-papers to check the 'answers'

3. How many sides does a pentagon have?

_____

4. Write two odd numbers between 30 and 40.

_____ _____

5.

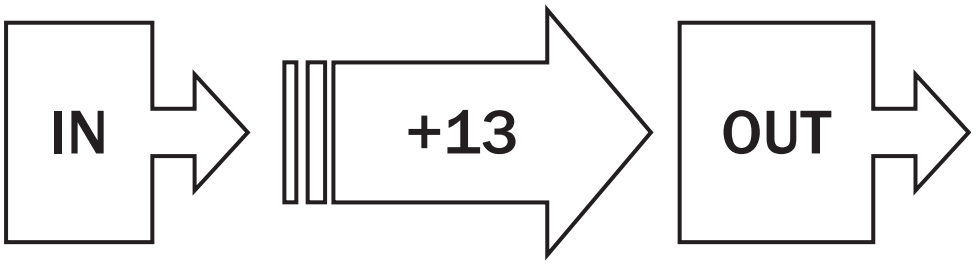

Write the missing numbers going in and coming out of the number machine?

IN	46				65
OUT			39		78

© piacademy.co.uk - All rights reserved
Visit piacademy.co.uk/7-plus-papers to check the 'answers'

6. Complete the following calculations using >,< and =

a) 23 + 44 ☐ 12 + 13

b) 7 + 13 ☐ 31 + 10

7. Complete this multiplication grid.

X	3	2	4	6
5				
10				
2				

8.

45 + ☐ = 67

© piacademy.co.uk - All rights reserved
Visit piacademy.co.uk/7-plus-papers to check the 'answers'

9.

32 + 4 = 12 + ☐

10. Fill in the blank spaces of this number sequence.

310 ◯ 330 ◯ 350 ◯

11. Draw a ring round the numbers which are multiples of 5.

535 417 360

26 25 511

12. Write these numbers in words.

a) 67 _____

b) 83 _____

c) 49 _____

© piacademy.co.uk - All rights reserved
Visit piacademy.co.uk/7-plus-papers to check the 'answers'

13.

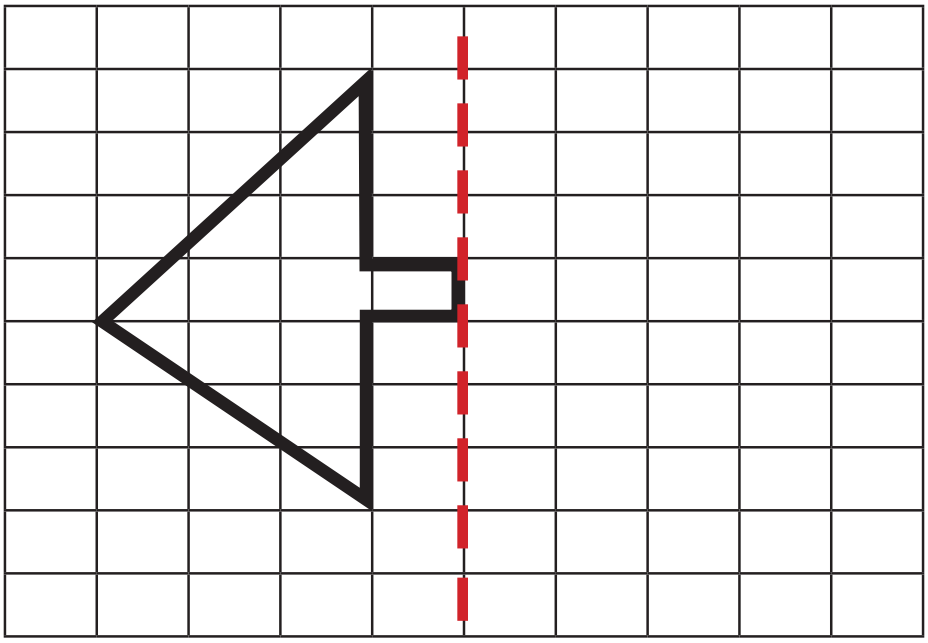

This shape is held infront of a mirror. Draw its mirror image using scale.

Mirror

14. Josh bought 5 apples. He paid with 60p and got 10p change. How much did each apple cost?

_____

15. I am thinking of a number. It has a 7 in the ones column, 3 in the hundreds column and a 2 in the tens column. Write down this number.

_____

© piacademy.co.uk - All rights reserved
Visit piacademy.co.uk/7-plus-papers to check the 'answers'

16. **Draw lines to match the fraction to the shape.**

$\frac{1}{8}$

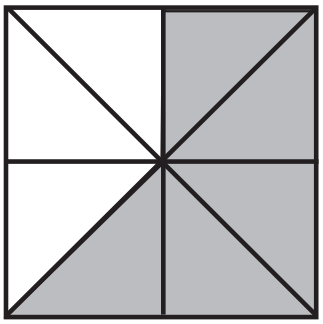

$\frac{4}{6}$

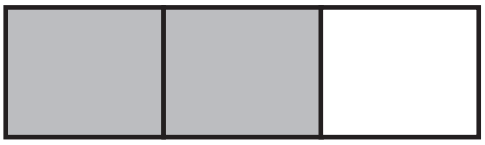

$\frac{2}{3}$

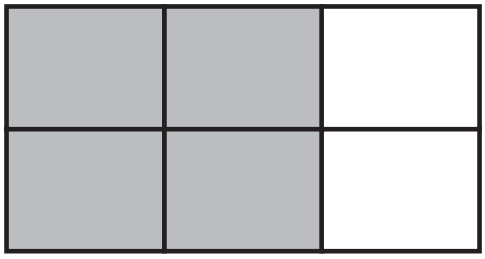

$\frac{5}{8}$

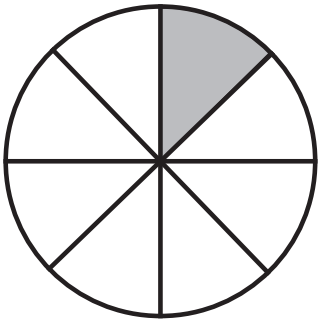

© piacademy.co.uk - All rights reserved
Visit piacademy.co.uk/7-plus-papers to check the 'answers'

17.

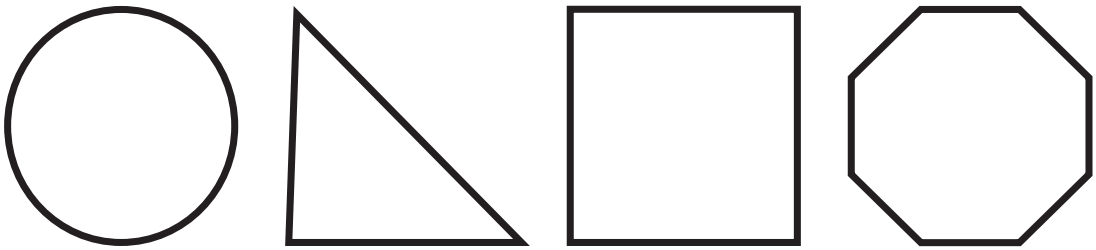

Join each shape to its name using a pencil line.

Triangle	Circle	Octagon	Square

18. Which two numbers add together to make 1500?

300 750 600 750 200

_____ _____

19. What is 6 more than 89? ☐

20. Match the items on the left to how much you think they weigh.

1)	A pen	a)	4kg
2)	A notebook	b)	20g
3)	A cat	c)	150g

© piacademy.co.uk - All rights reserved

21. Using the digits 7, 8 and 1 write down.

a) The largest number you can make _____

b) The smallest number you can make _____

22.

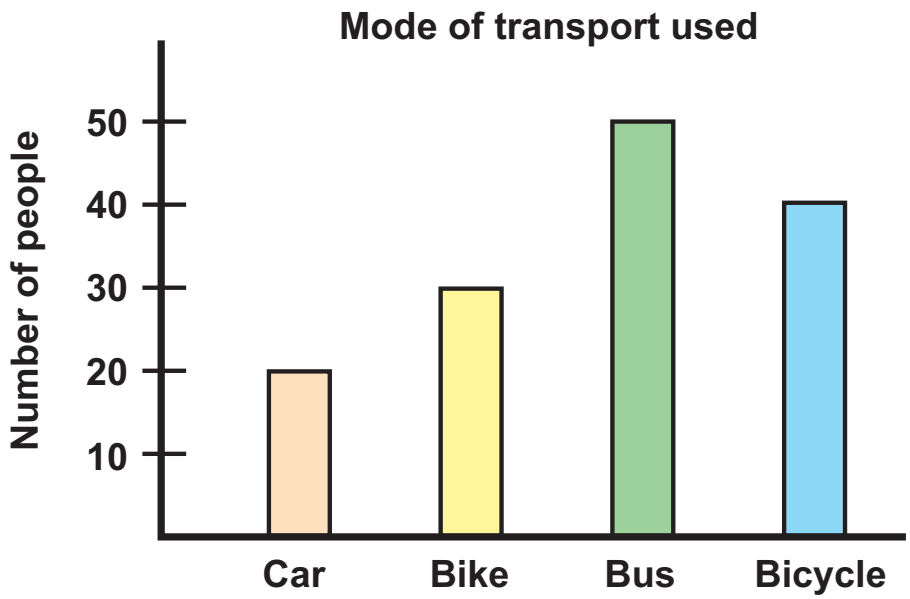

Look at the barchart below.
Answer the questions underneath.

a) How many people own a car? _____

b) How many people own a bike and a bus? _____

c) How many people own a bicycle? _____

© piacademy.co.uk - All rights reserved
Visit piacademy.co.uk/7-plus-papers to check the 'answers'